Name _____ Date _____ Class _____

LESSON 9-3

Area of Composite Figures

Practice and Problem Solving: A/B

Estimate the area of each figure. Each square represents 1 square foot.

1. 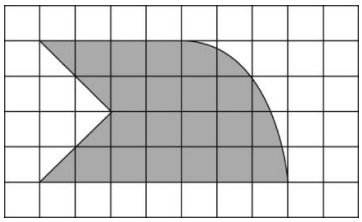

_____

2. 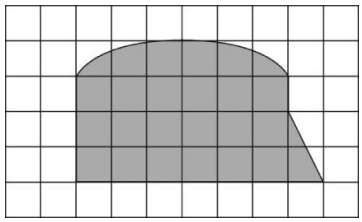

_____

Find the area of each figure. Use 3.14 for π.

3. 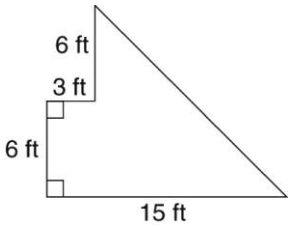

_____

4. 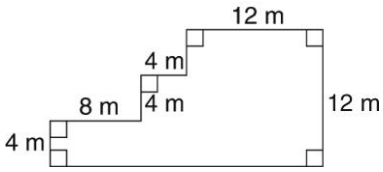

_____

5. 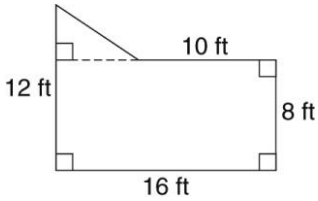

_____

6. 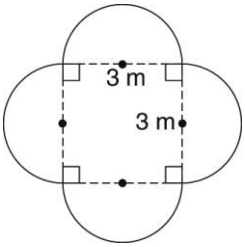

_____

7. 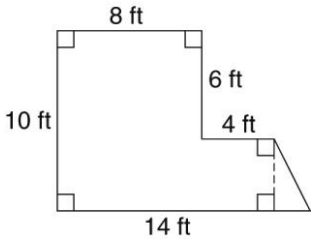

_____

8. 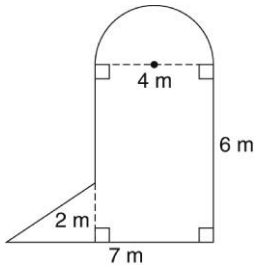

_____

9.

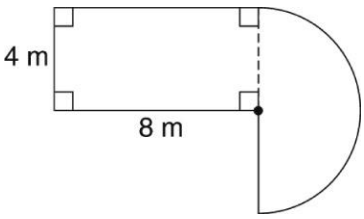

Marci is going to use tile to cover her terrace. How much tile does she need?

_____

Original content Copyright © by Houghton Mifflin Harcourt. Additions and changes to the original content are the responsibility of the instructor.